NAME _____ DATE _____

USING MATH DRAWINGS TO PARTITION

Use math drawings to partition rectangle with square tiles, and relate to repeated addition.

1)

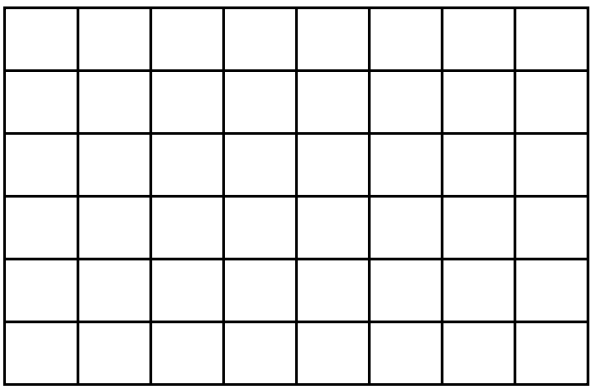

Shade in an array with 4 columns of 6.

Write a repeated addition sentence for the array.

4 columns of 6.

__ + __ + __ + __ = ___.

2)

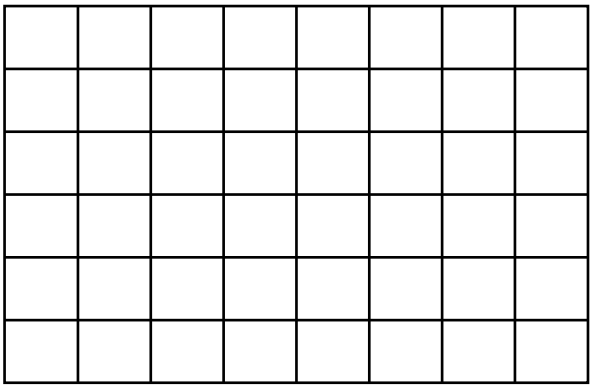

Shade in an array with 5 columns of 6.

Write a repeated addition sentence for the array.

5 columns of 6.

__ + __ + __ + __+ __ = ___.

3)

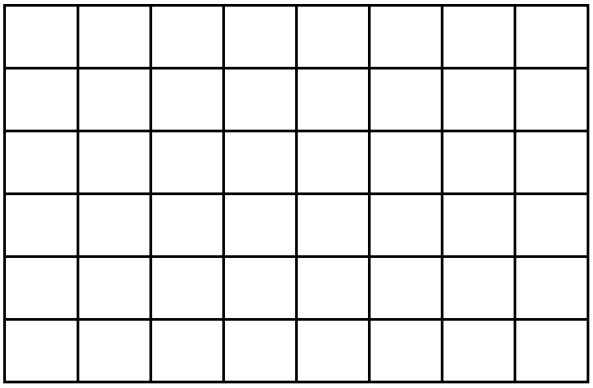

Shade in an array with 6 rows of 8.

Write a repeated addition sentence for the array.

6 rows of 8.

__ + __ + __+ __ + __+ __ = ___.

edubuzzkids.com © 2015. All Rights Reserved.